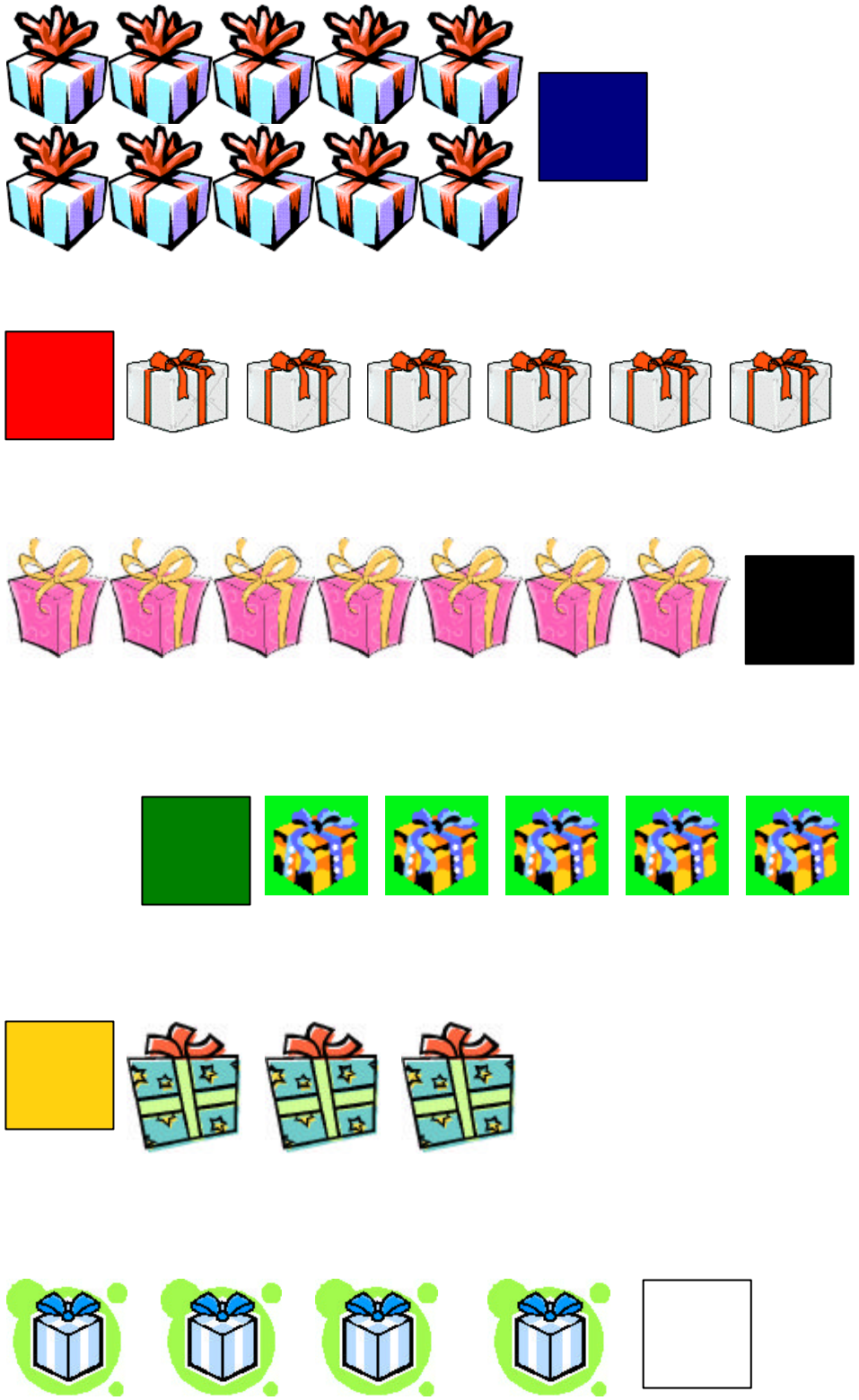

Hoeveel pakjes tel jij?

	4
	3
	6
	10
	7
	5

Antwoorden: Hoeveel pakjes tel jij?

	4
	3
	6
	10
	7
	5