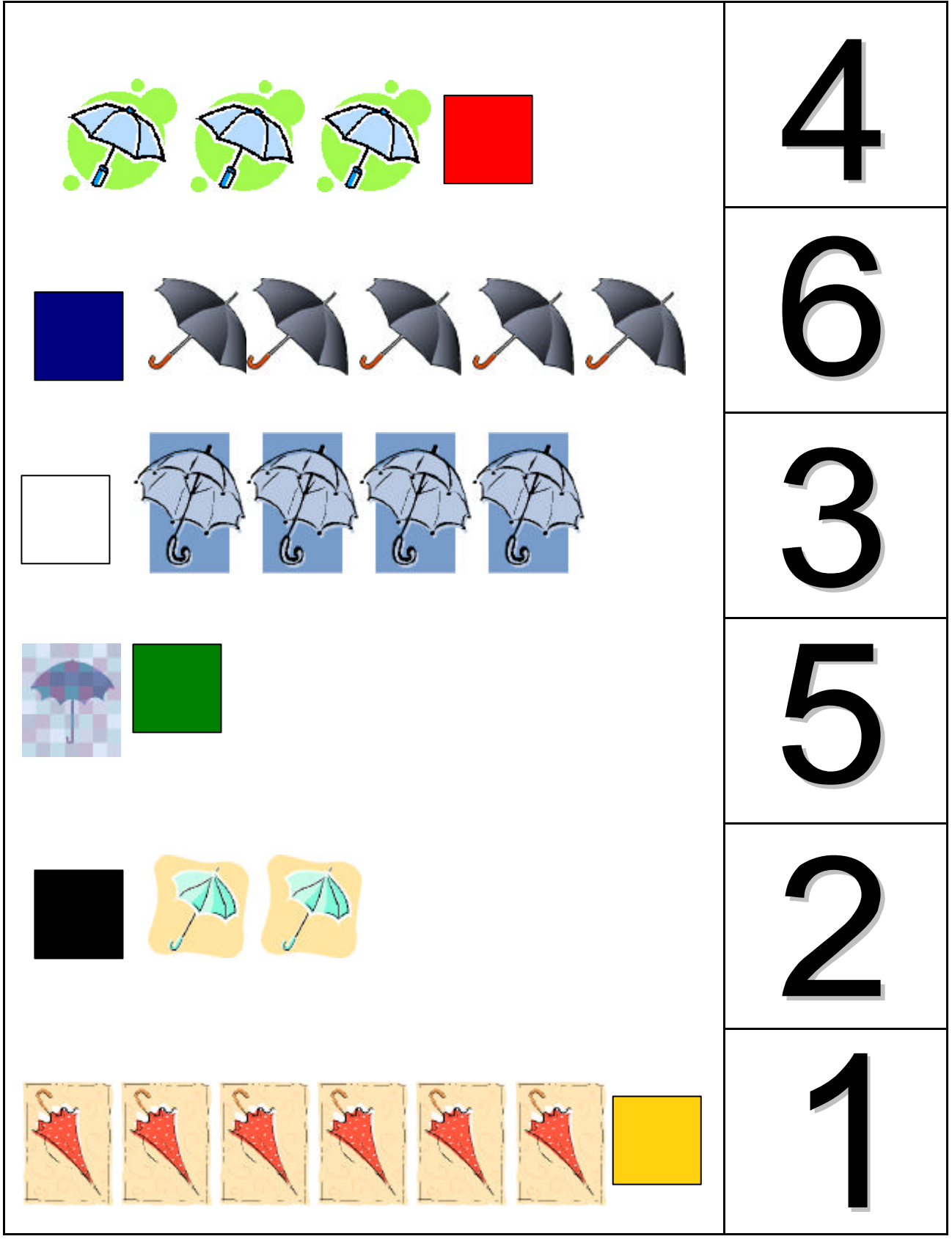

Hoeveel paraplu’s tel jij?

Antwoorden: Hoeveel paraplu’s tel jij?

	4
	6
	3
	5
	2
	1