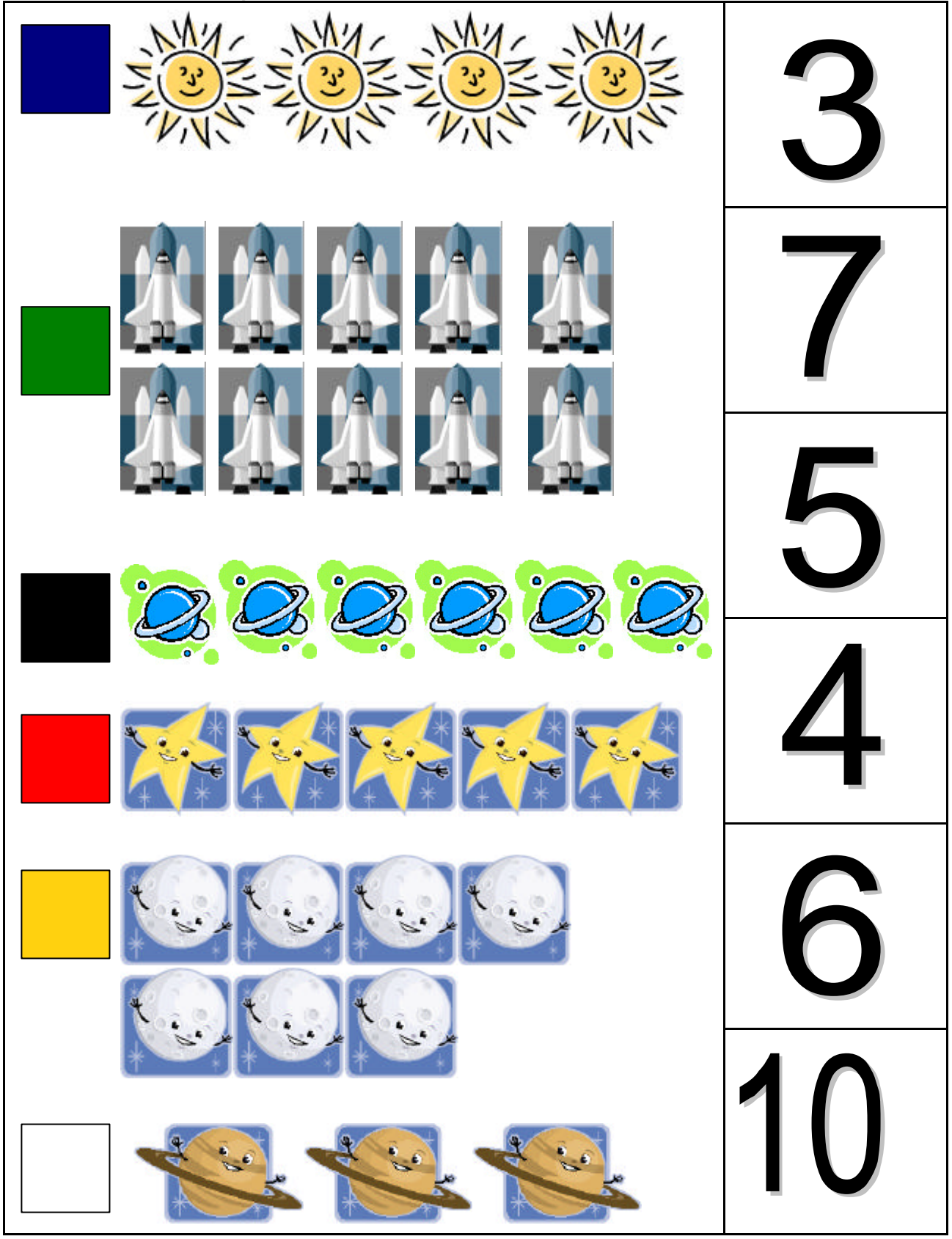

Hoeveel dingen uit de ruimte tel jij?

Antwoorden: Hoeveel dingen uit de ruimte tel jij?

	3
	7
	5
	4
	6
	10