Zet een cirkel om het juiste aantal

4	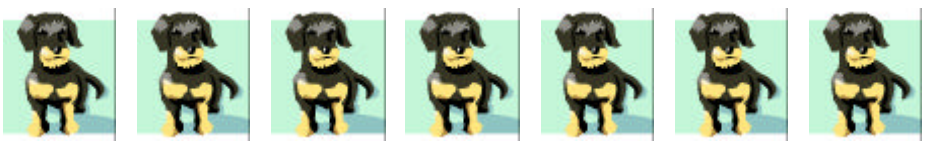
7	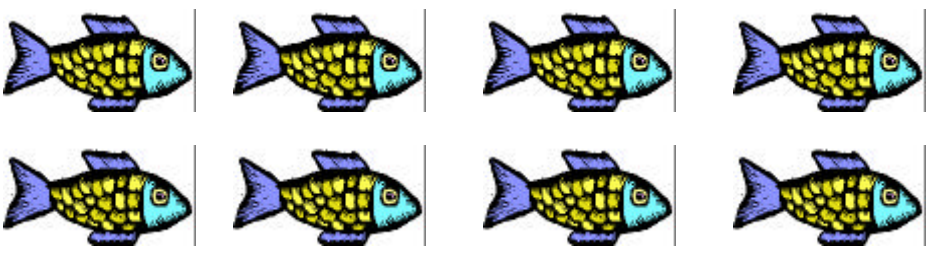
10	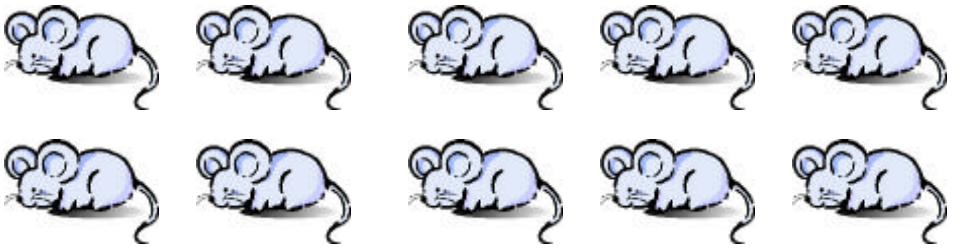
8	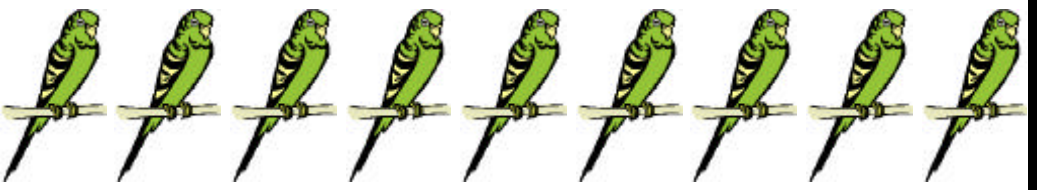
2	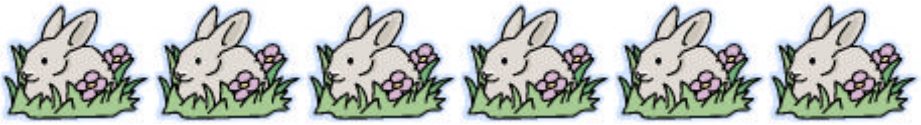
5	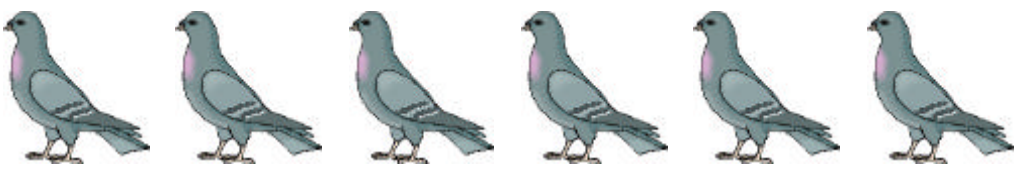